ANGLES & SHAPES VOCABULARY

Name: _____

Complete the sentence with a key Maths word. You have been given the first letter.

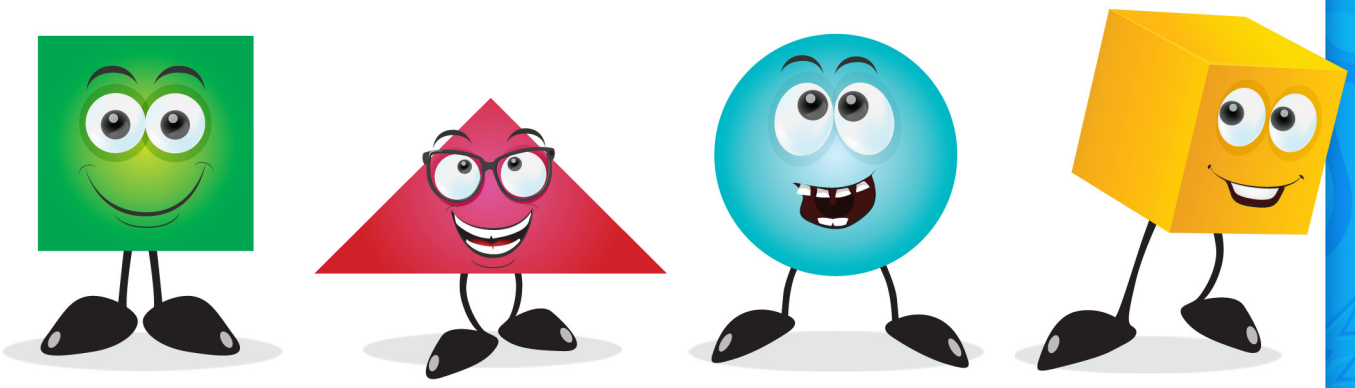

Name these shapes

S _____ T _____ C _____ C _____

A square has 4 s _____

Name these shapes

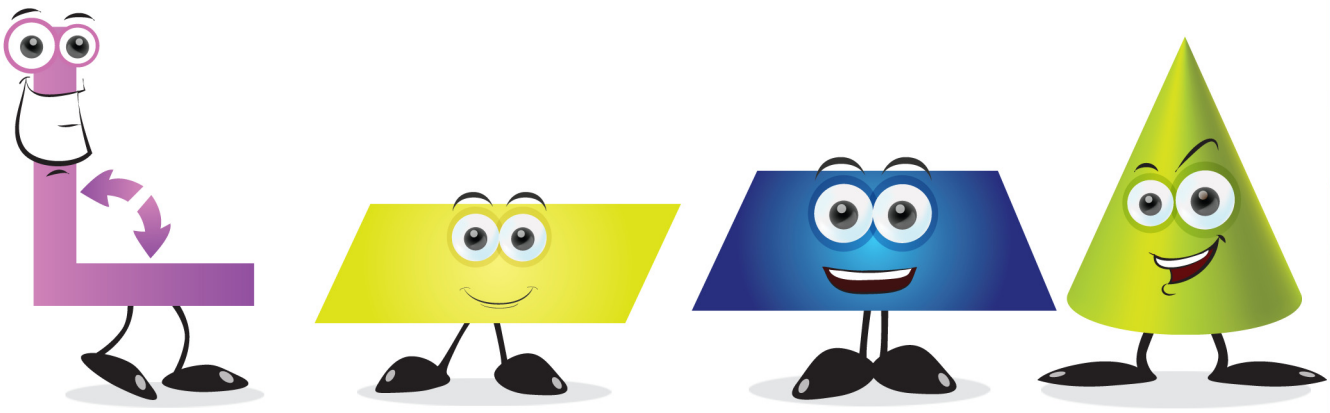

R _____ P _____ T _____ C _____

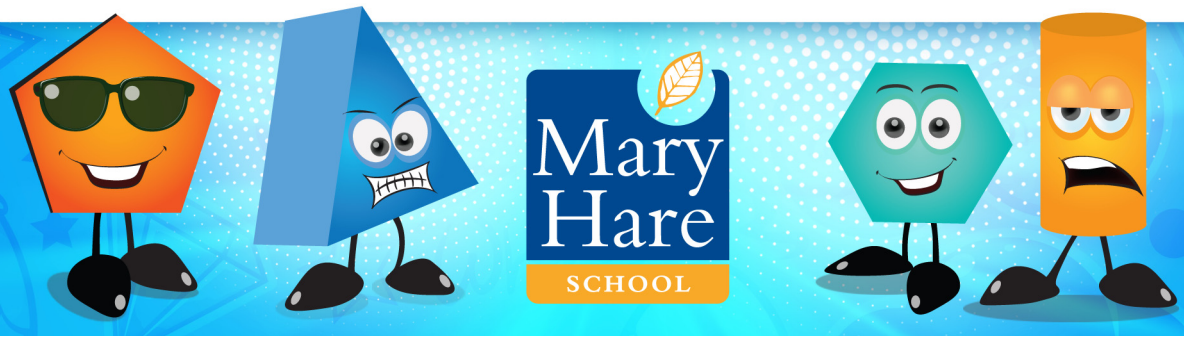

Mary Hare SCHOOL

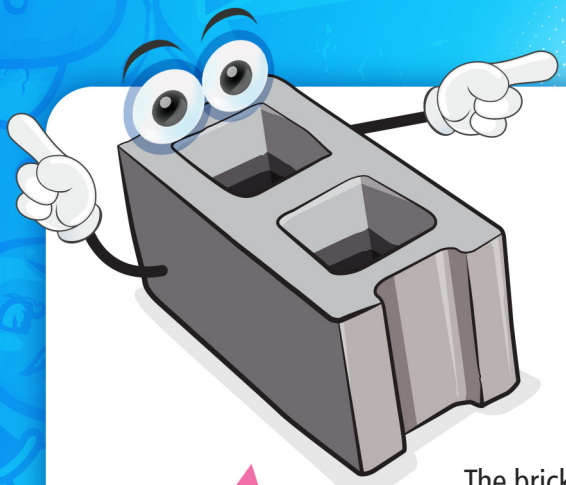

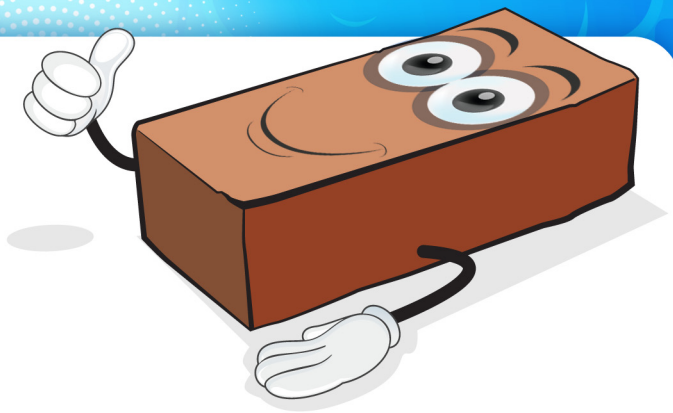

The brick on the left is hollow.

The brick on the right is s _____

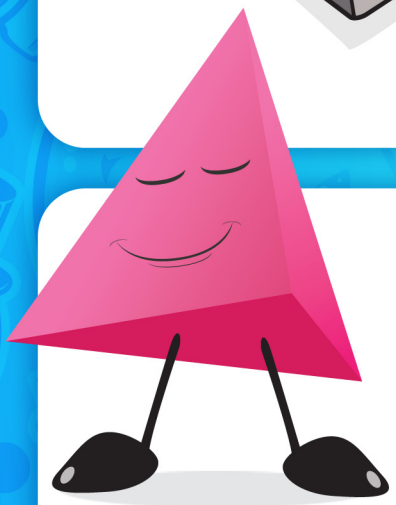

This is a triangular b _____ pyramid.

A straight line that touches a circle at a single point: T _____

The general term for all straight sided 2D shapes: P _____

The general term for a 3D shape that has the same cross-section throughout: P _____

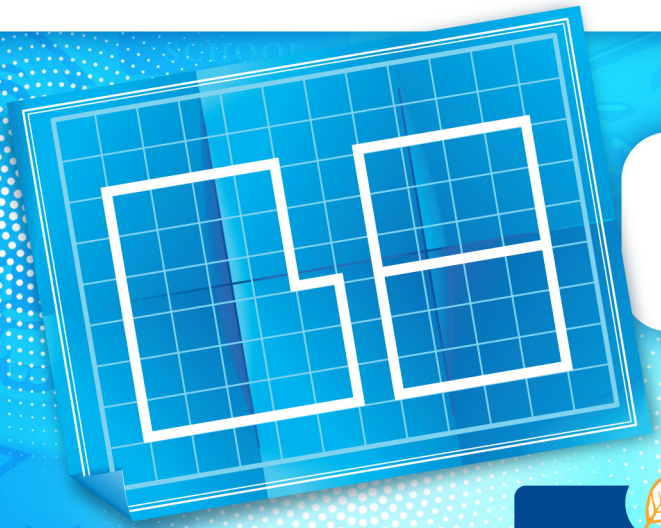

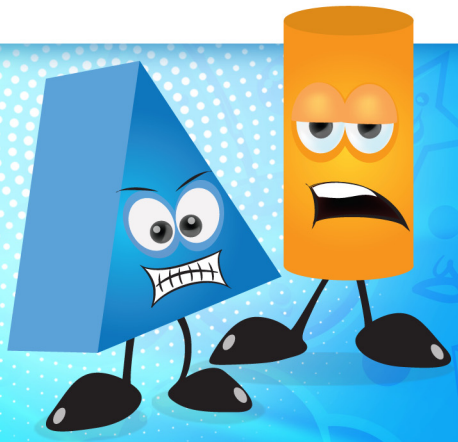

These drawings are front and side

e _____ of a 3D shape.

Mary Hare SCHOOL